BASIC BIOLOGY

Q1. Which of the following conditions corresponds to Hypoxic hypoxia?

- When arterial pCO2 is 40 mm of Hg
- When arterial pCO2 rises above 50 mm of Hg
- When arterial pO2 is 100 mm of Hg
- When arterial pO2 falls below 100 mm of Hg

Q2.

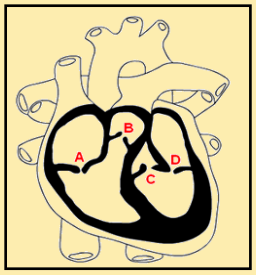

Identify the pulmonary semi lunar valve?

- A
- B
- C
- D

Q3. Mr. Sisodia was admitted to the Metro hospital with pancreatitis. While explaining to him the consumption of pancreatic enzyme as a supplement, the nurse told him _____.

- That the enzyme can be chewed with milk or tea
- That the enzyme should always be administered intravenously after the meals
- That the enzyme can be mixed with juice and consumed
- That the enzyme can be chewed with warm water

Q4.

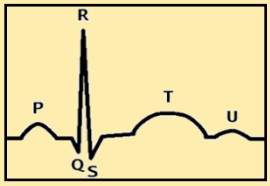

The QRS complex wave obtained on an electrocardiograph shown below is due to _____.

- Atrial depolarization
- Ventricular repolarization
- Atrial repolarization
- Ventricular depolarization

Q5. The nurse is in charge of taking care of a woman who had undergone hysterectomy 2 days back. The discharge teaching plan given by the nurse should not include which of the following?

- Use of oral contraceptives
- Restricting strenuous physical activity
- Light abdominal exercises

© Aspiring Minds Assessment Pvt. Ltd.

- A low-fat diet intake

© Aspiring Minds Assessment Pvt. Ltd.